Daniel

Use manipulatives to fill in the chart and ask comparison questions.

△	▱	⬡
24	12	5

Q Compute: △ ▱

How many *more* _____ than _____?

D: 24

12 | ?

P: 24

−12

A: there are 12 more △ than ▱.

V: 12

+12

24 ✓

Use manipulatives to fill in the chart and ask comparison questions.

△	▱	⬡
24	12	5

Make your own comparison

Q: How many less ⬡ than △?

D: 24

5 ?

D: 24

− 5

A: There are 19 less ⬡ than △.

V: 19

+ 5

24 ✓