Melissa

Use manipulatives to fill in the chart and ask comparison questions.

△	▱	⬡
24	12	5

Q Compute:

How many *more* △ _____ than ▱ _____?

Q

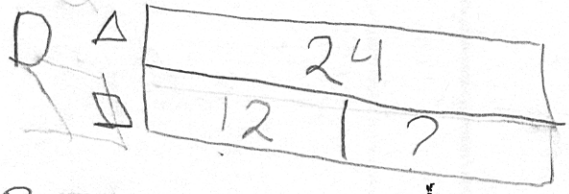

P 24-12=?

A There are 12 △ more than ▱

✓ 24-12=12 ✓

Use manipulatives to fill in the chart and ask comparison questions.

△	◇	⬡
24	12	5

Make your own comparison.

Q: How many more △ than ⬡?

D

24	
5	?

P $24-5=?$ $(24-4)-1$

$20-1$

A There are 19 △ more than ⬡.

✓