Use manipulatives to fill in the chart and ask comparison questions.

△	▱	⬡
24	12	5

Compute: △ ▱

How many *more* _____ than _____?

Q: How many more △ are there than ▱?

D:

24 ▱	
12 △	?

P: 24 - 12 = ?

A: There are 12 more △ than ▱.

✓: 12 + 12 = 24

24 - 12 = 12

Rachel

Use manipulatives to fill in the chart and ask comparison questions.

△	▱	⬡
24	12	5

Make your own comparison.

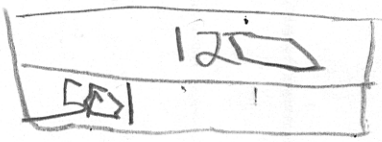

Q: How many less ⬡ are there than ▱?

D:

P: 12 - 5 = ?

A There are 7 less ⬡ than ▱

V: $\begin{array}{r} 12 \\ -5 \\ \hline 7 \end{array}$ $\begin{array}{r} 12 \\ -7 \\ \hline 5 \end{array}$ $\begin{array}{r} 7 \\ +5 \\ \hline 12 \end{array}$ $\begin{array}{r} 5 \\ +7 \\ \hline 12 \end{array}$